Dividing with a Numberline

Name:

Use the numberline to solve each problem. The first is marked for you.

1)

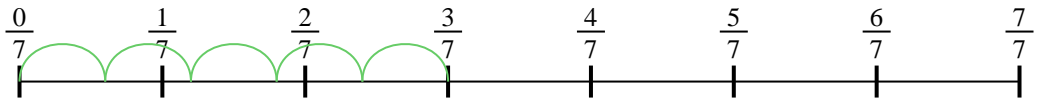

$\frac{3}{7} \div 5$

2)

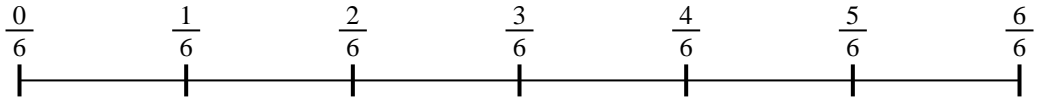

$\frac{2}{6} \div 3$

3)

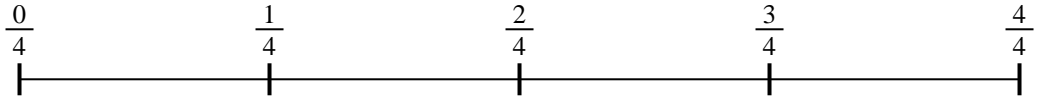

$\frac{2}{4} \div 4$

4)

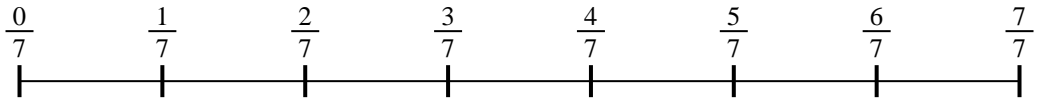

$\frac{2}{7} \div 5$

5)

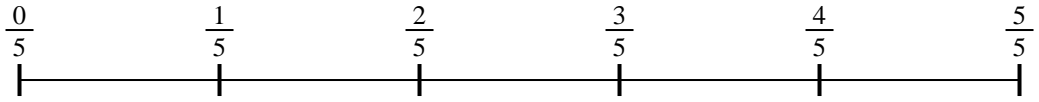

$\frac{3}{5} \div 6$

6)

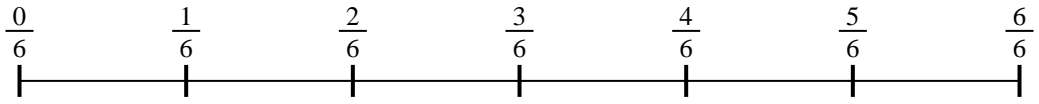

$\frac{5}{6} \div 2$

7)

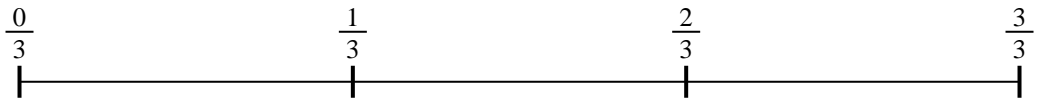

$\frac{2}{3} \div 2$

8)

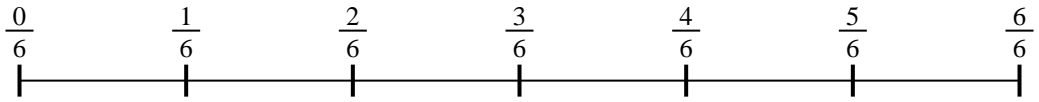

$\frac{5}{6} \div 6$

9)

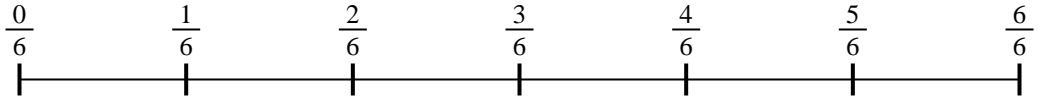

$\frac{4}{6} \div 6$

Answers

1. _____
2. _____
3. _____
4. _____
5. _____
6. _____
7. _____
8. _____
9. _____

1-9	89	78	67	56	44	33	22	11	0

Dividing with a Numberline

Name: **Answer Key**

Use the numberline to solve each problem. The first is marked for you.

1)

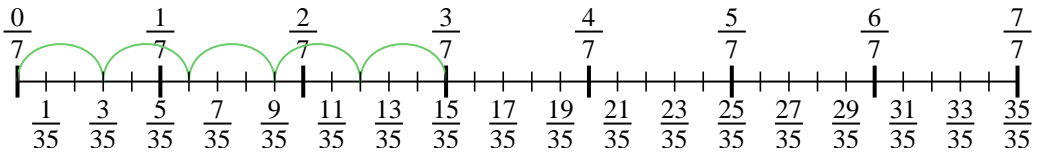

$\frac{3}{7} \div 5$

2)

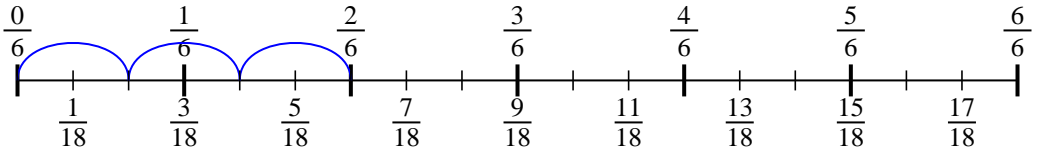

$\frac{2}{6} \div 3$

3)

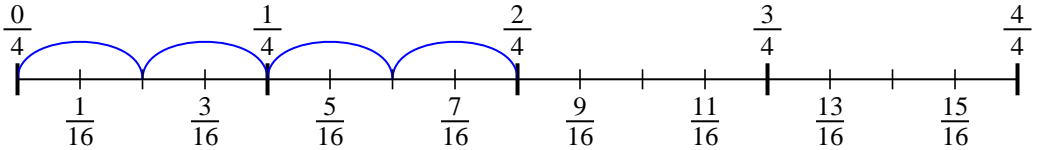

$\frac{2}{4} \div 4$

4)

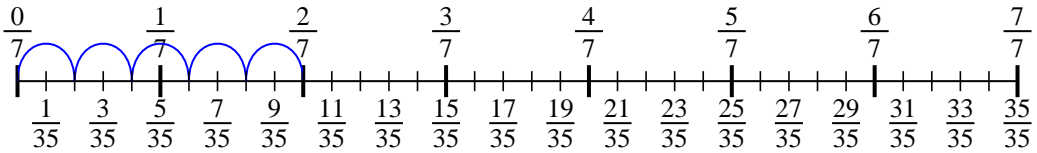

$\frac{2}{7} \div 5$

5)

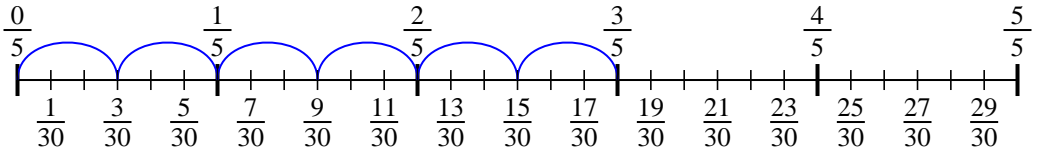

$\frac{3}{5} \div 6$

6)

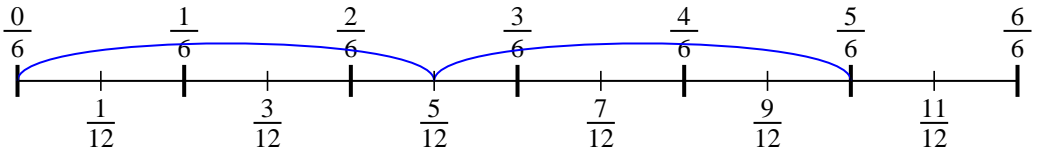

$\frac{5}{6} \div 2$

7)

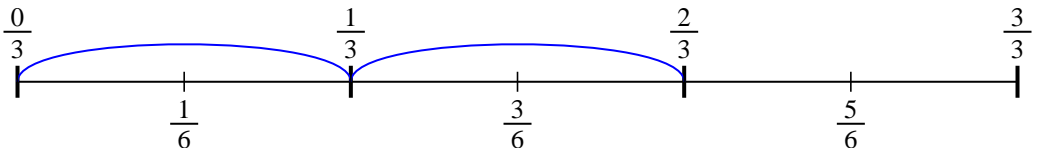

$\frac{2}{3} \div 2$

8)

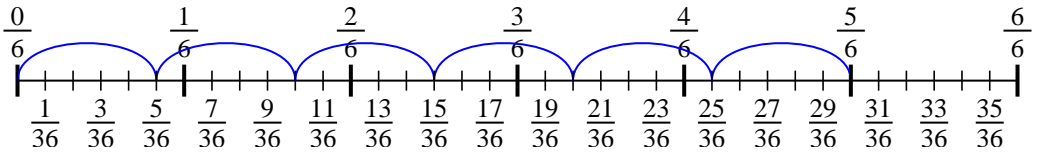

$\frac{5}{6} \div 6$

9)

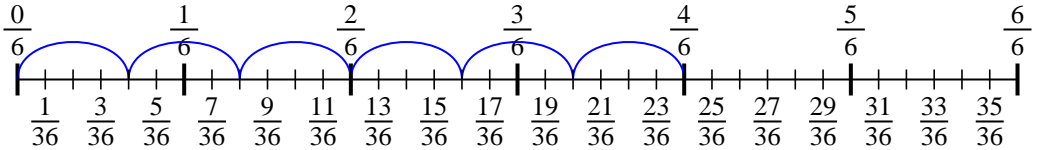

$\frac{4}{6} \div 6$

Answers

1. $\frac{3}{35}$
2. $\frac{2}{18}$
3. $\frac{2}{16}$
4. $\frac{2}{35}$
5. $\frac{3}{30}$
6. $\frac{5}{12}$
7. $\frac{2}{6}$
8. $\frac{5}{36}$
9. $\frac{4}{36}$

1-9	89	78	67	56	44	33	22	11	0

Dividing with a Numberline

Name:

Use the numberline to solve each problem. The first is marked for you.

$^{2}/_{18}$	$^{5}/_{12}$	$^{5}/_{36}$	$^{2}/_{16}$
$^{4}/_{36}$	$^{3}/_{35}$	$^{2}/_{35}$	$^{3}/_{30}$
$^{2}/_{6}$			

1)

2)

3)

4)

5)

6)

7)

8)

9)

Answers

1. _____
2. _____
3. _____
4. _____
5. _____
6. _____
7. _____
8. _____
9. _____

1-9	89	78	67	56	44	33	22	11	0